NAME DATE **Lesson 1-12**

Unit 1 Self Assessment

① Count. Fill in the missing numbers.

9, _____, 11, 12, _____, _____, 15, _____

②

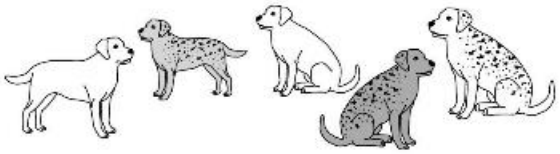

How many white dogs are there?

_____ white dogs

How many dogs are there in all?

_____ dogs

③

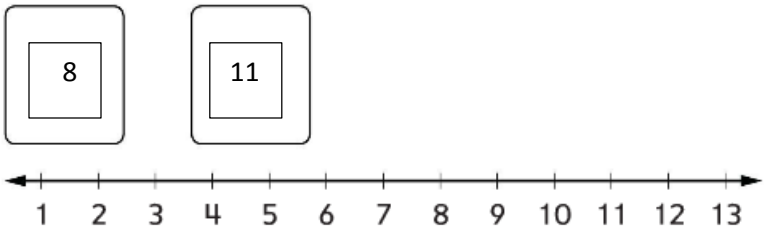

Circle the winner of this round of *Top-It*.

How can the number line help you find the winner?

_____

_____

NAME DATE **Lesson 1-12**

Unit 1 Self Assessment

④ Jan has 6 pencils. Tom has 2 pencils.

How many pencils do they have in all?

_____ pencils

⑤ Sam had 8 marbles. He lost 4 marbles.

How many marbles does Sam have now?

_____ marbles

⑥ Fill in the totals.

Favorite Pets		
Pet	**Tally Marks**	**Total**
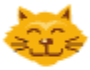	卌 卌	
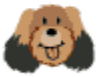	IIII	
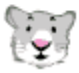	卌 I	

How many children like hamsters?

_____ children

What does each / stand for in the tally chart?

_____

NAME DATE **Lesson 1-12**

Unit 1 Self Assessment

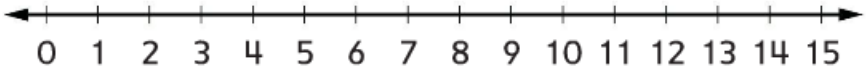

7 Start at 8. Count up 4 hops. Where do you land? _____

8 Start at 13. Count back 5 hops. Where do you land? _____